# W/C 15.01.21 Seesaw Highlights.

Class 3

# Geography

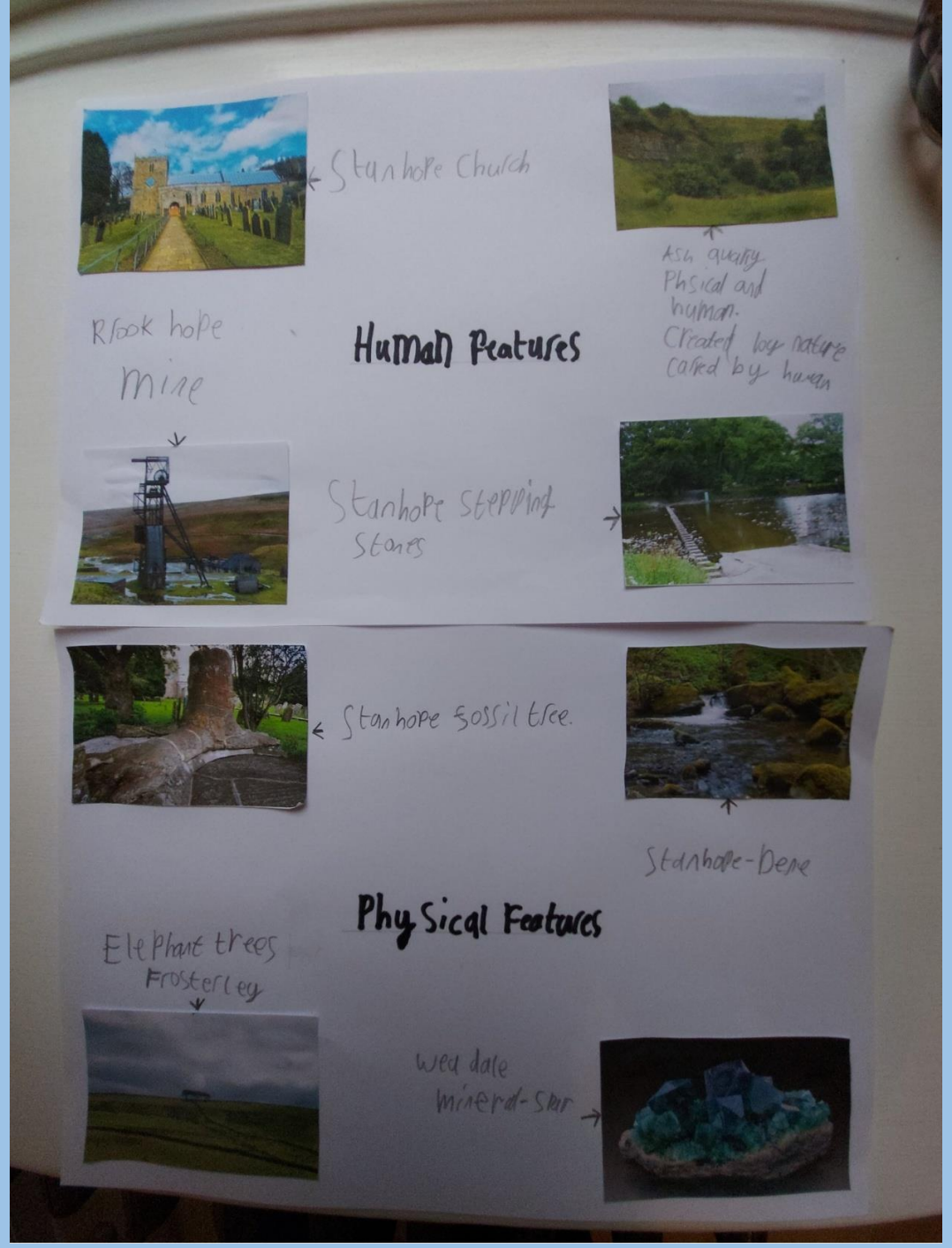

Chester did a fantastic pair of posters showing the human and physical features of Stanhope and the local area.

# Art

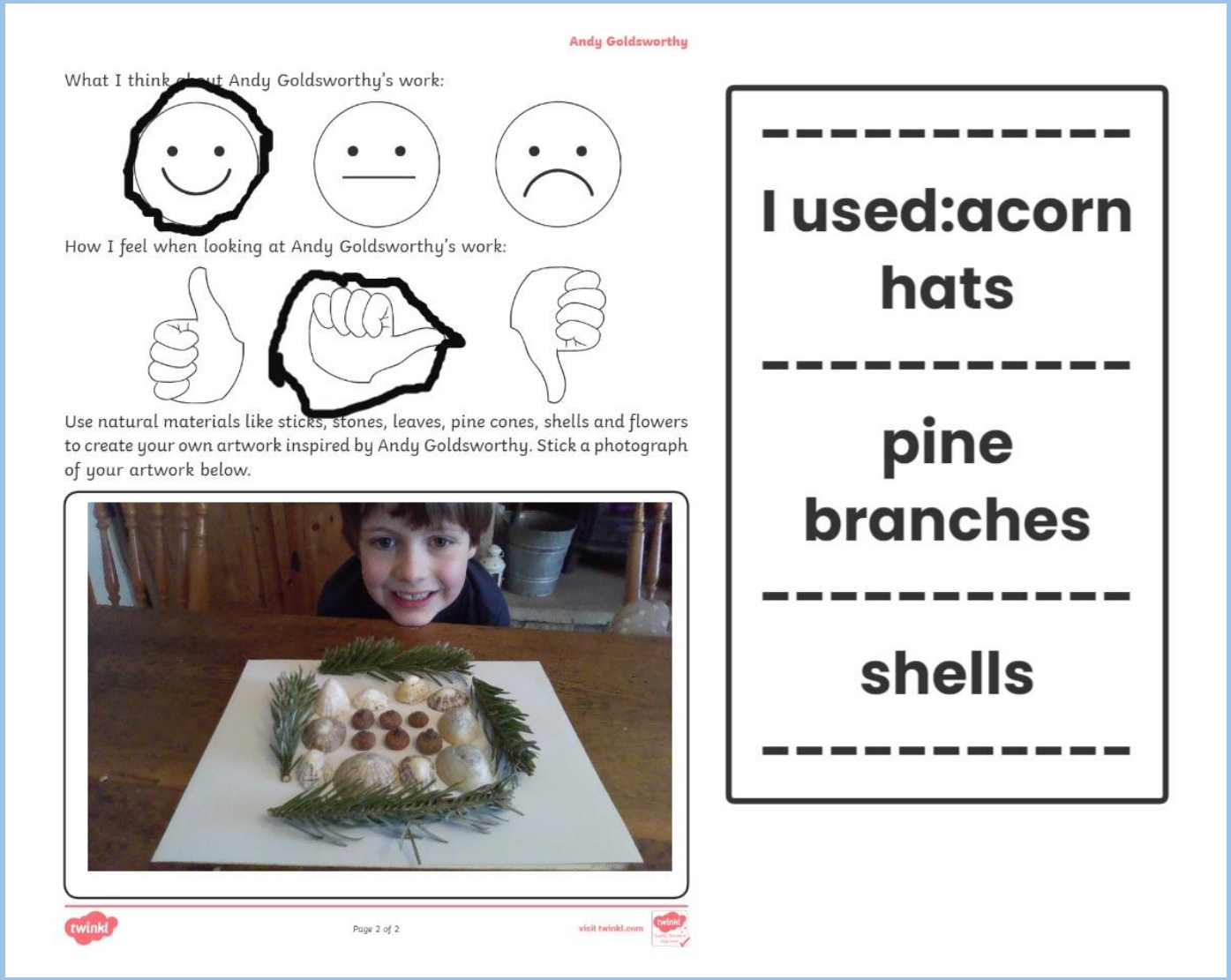

Jack went out and collected some natural resources for his piece of Andy Goldsworthy inspired natural art.

Andy Goldsworthy

What I think about Andy Goldsworthy's work:

How I feel when looking at Andy Goldsworthy's work:

Use natural materials like sticks, stones, leaves, pine cones, shells and flowers to create your own artwork inspired by Andy Goldsworthy. Stick a photograph of your artwork below.

I used:acorn hats

pine branches

shells



visit twinkl.com

# Maths

The children have had to learn to complete their Maths tasks in different ways. How quickly they have adapted to doing this on Seesaw is amazing.

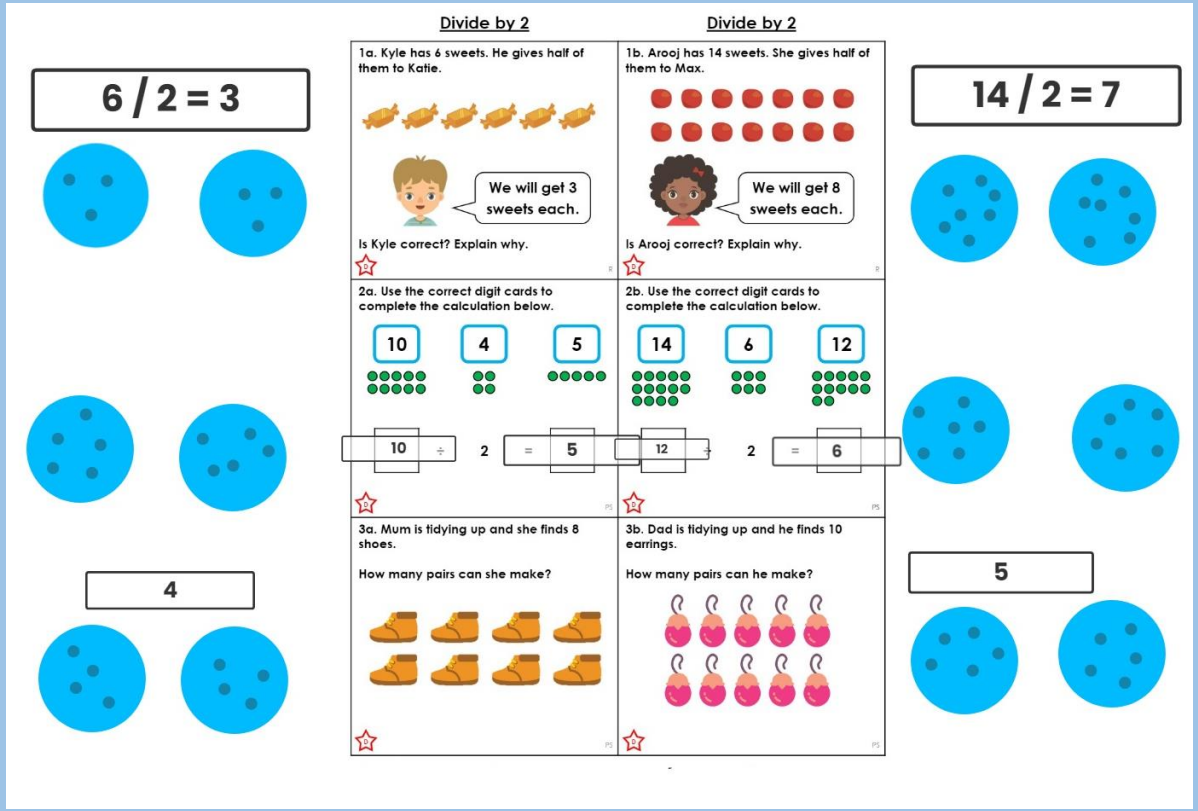


Jake

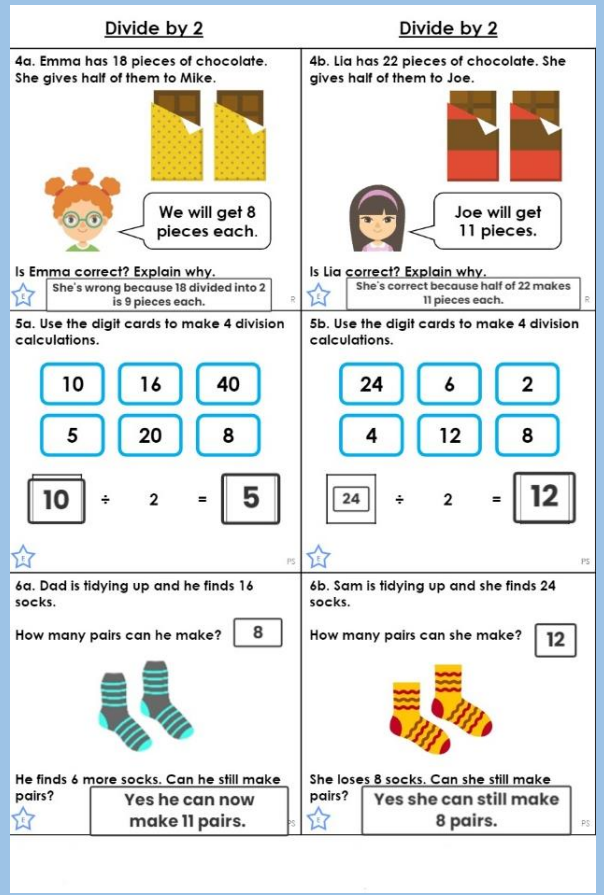


Lily

# Character Development

The children designed posters about how to use Seesaw safely and appropriately.

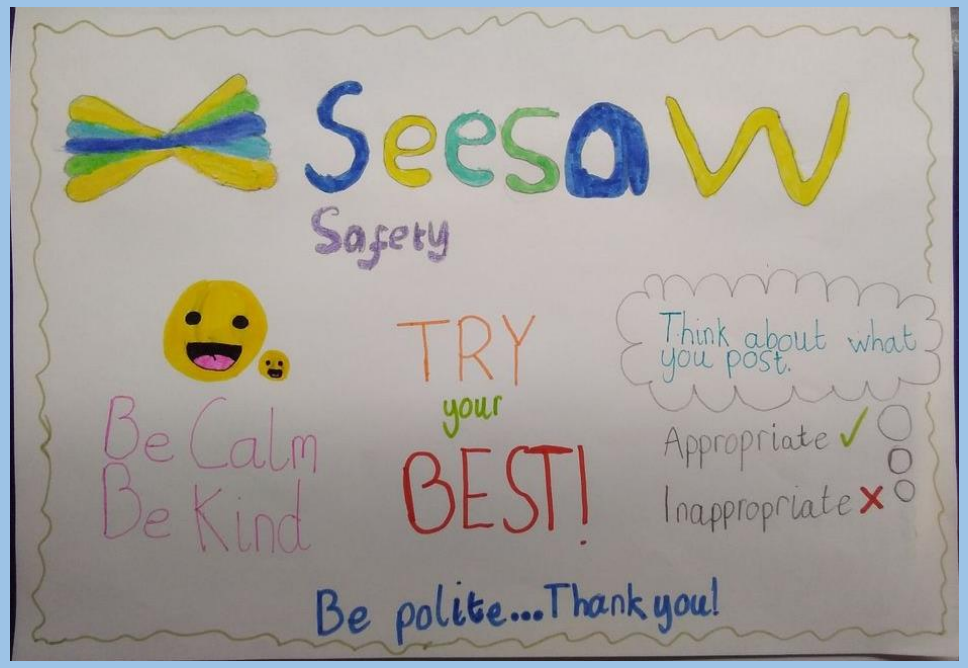


**Amina**

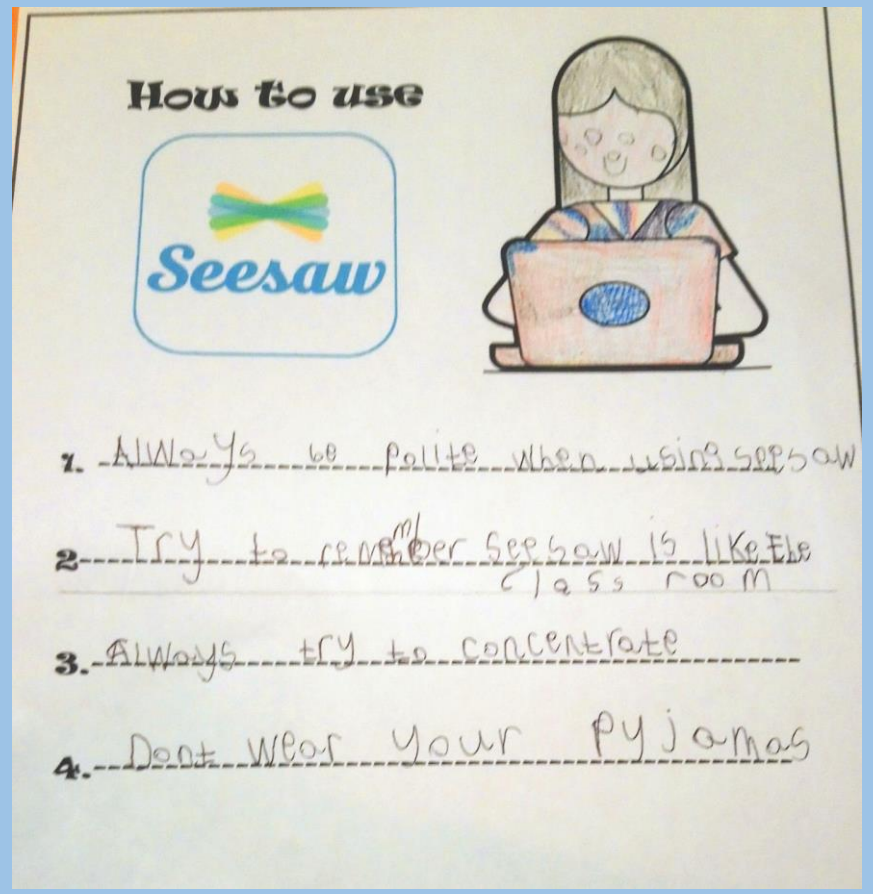


**Aarohi**